education

Department:
Education
North West Provincial Government
REPUBLIC OF SOUTH AFRICA

PROVINCIAL ASSESSMENT

GRADE 6

SOCIAL SCIENCES (GEOGRAPHY)
JUNE 2024

MARKS: 40

TIME: 1 hour

LEARNER : _____

SCHOOL : _____

LEO : _____

DISTRICT : _____

QUESTION	TOTAL MARKS	LEARNER'S MARKS
1. Map skills	15	
2. Trade	25	
TOTAL	**40**	

This question paper consists of 10 pages.

Copyright reserved

INSTRUCTIONS AND INFORMATION

Read the following instructions carefully before answering the questions.

1. Answer ALL the questions.
2. Write ALL the answers in the space provided.
3. Present your answers according to the instructions for each question.
4. SECTION A: Term 1 content

   SECTION B: Term 2 content
5. Write neatly and legibly.

Copyright reserved

SECTION A: MAP SKILLS

QUESTION 1

1.1 Circle the correct answer e.g. 1.1.4 A

1.1.1 The line that divides the earth into northern and southern hemispheres.

A Meridian
B North pole
C Equator
D South Pole (1)

1.1.2 The parallel lines that run from the east to the west around the earth.

A Latitudes
B Horizontals
C Equatorial
D Degrees (1)

1.1.3 The lines of longitude are also known as …

A Greenwhich lines.
B Longitudinal lines.
C Vertical lines.
D Meridian lines. (1)

(3 x 1) (3)

1.

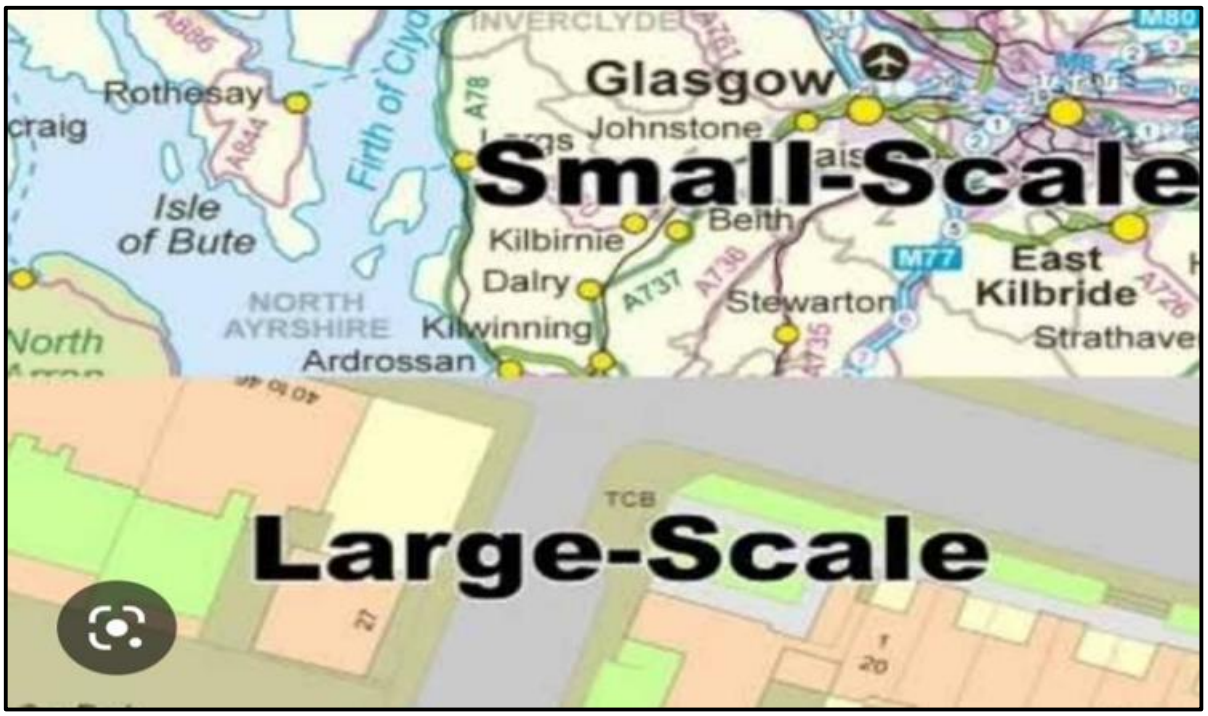

FIGURE 1.2: Small Scale and Large scale map.

2 Study the MAP below and answer the questions that follow.

[From: http://www.geo.hunter.cuny.edu/~jochen/gtech361/lectures/lecture02]

1.2.1 What is the difference between the small and large scale maps? (2 x 1) (2)

Small scale map _____

Large scale map _____

1.

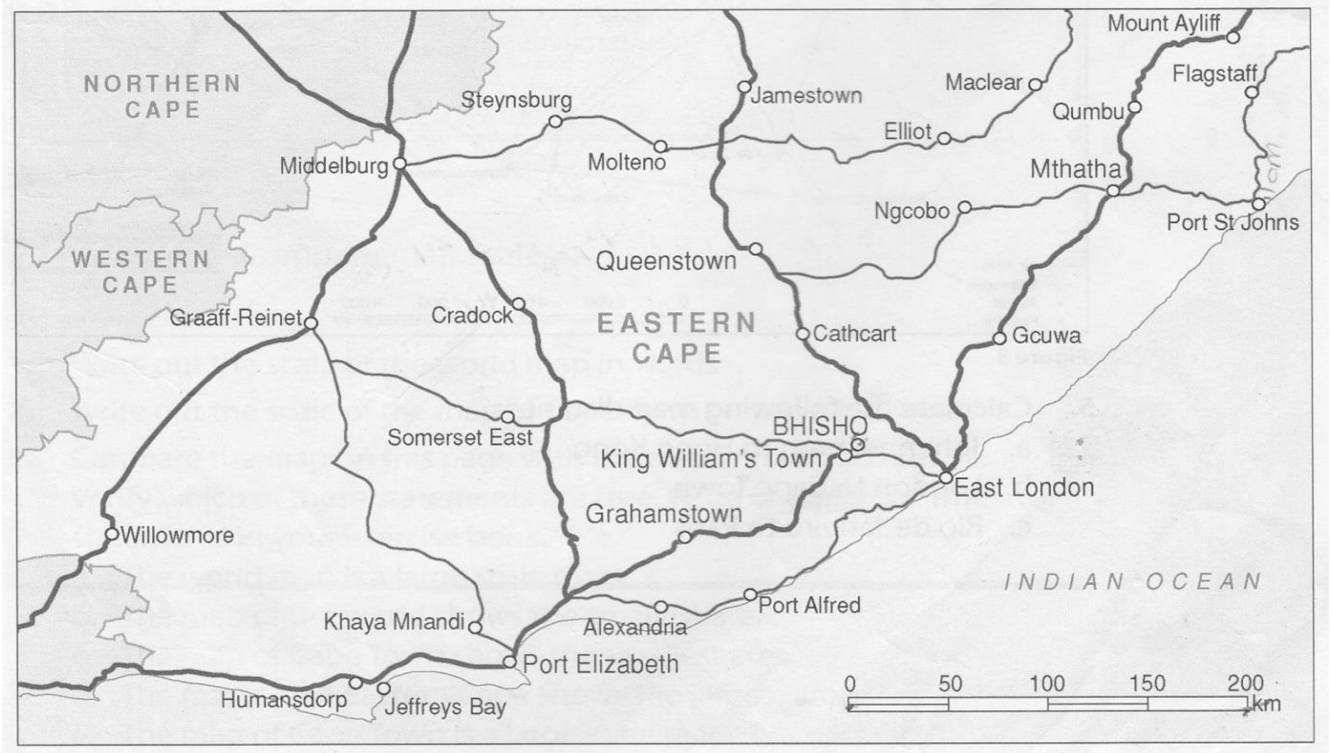

FIGURE 1.3: Map of the eastern side of South Africa.

3 Study the MAP below and answer the questions follow.

[Adapted from *Platinum Social Sciences*]

1.3.1 Define the term *Scale.* (2)

_____

_____

1.3.2 Using the map scale, measure and calculate the distance from Graaff-Reinet to East London. (3 x 1) (3)

_____

_____

_____

1.3.3 Which type of scale is used on the map? FIGURE 1.3 (1)

_____

1.3.4 Identify the ocean on the map above. (1)

_____

1.4 Study the INDEX below and answer the questions that follow.

FIGURE 1.4: Atlas index

Contents

Map skills
Map symbols 4 – 5
Direction 6
Lines of latitude and longitude 7
Scale 8 – 9

South Africa
Physical 10 –11
Political 12 –13
Climate 14
Vegetation 14
Agriculture 15
Mining and minerals 15

South Africa's provinces
Northern Cape 16 – 17
Western Cape 18 – 19
Eastern Cape 20 – 21
KwaZulu-Natal 22
Mpumalanga 23
Limpopo 24
North West 25
Free State 26
Gauteng 27

World
Physical 28 – 29
Political 30 – 31
Climate and vegetation 32 – 33
Population 34 – 35

The continents and the Pacific Ocean
Africa – political 36
Africa – physical 37
Asia 38
Europe 39
Australia and New Zealand 40
North America 41
South America 42
Pacific Ocean and Islands 43
Antarctica 44

Earth in space
The solar system 45
Seasons and time zones 46
The moon 47

Index
Index of place names 48 – 52

[Taken from *Platinum Social Sciences Grade 6]*

1.4.1 How many pages does this atlas have? (1)

_____

1.4.2 In which pages do we find the following information?

(a) North West _____ (1)

(b) Mining and minerals_____ (1)

[15]

TOTAL SECTION A: 15

SECTION B: TRADE

QUESTION 2

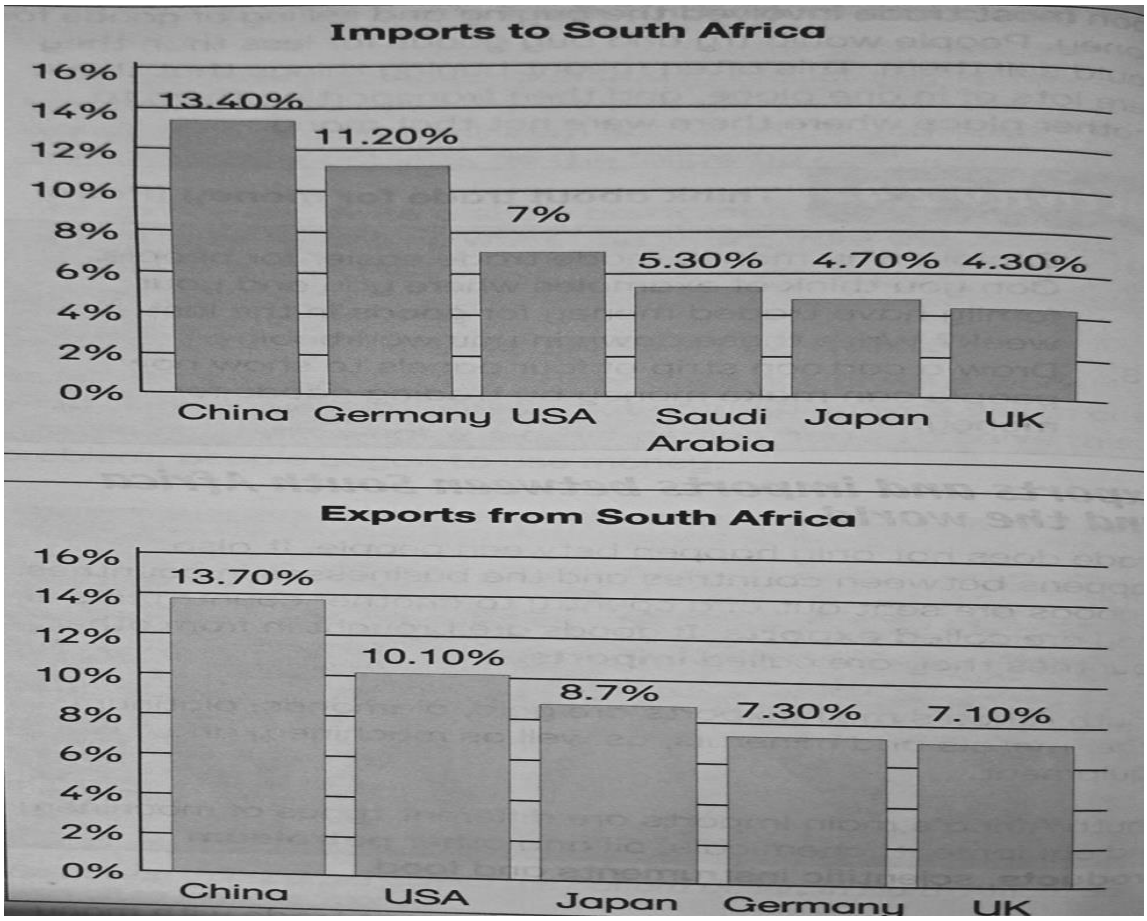

FIGURE 2.1: Bar graph about South Africa's trading partners.

Study the GRAPH below and the answer questions that follow.

[Taken from *Our world our society Learners Book Grade 6]*

2.1 Define the following terms:

2.1.1 Trade: (2 x 1) (2)

_____

_____

2.1.2 Imports: (2 x 1) (2)

_____

_____

2.2.1 Which country is the biggest trading partner with South Africa? (1)

_____

2.2.2 How much is the percentage of the exports of the country mentioned above in question 2.2.1 (1)

_____

2.2.3 Identify ONE country which imports to South Africa but do not export. Refer to the graph above. (1)

_____

2.3 Export more versus import more:

2.3.1 Do you think it is better to export more or import more? (1)

_____

2.3.2 Provide reason for your answer in question 2.3.1 above? (2 x 1) 2)

_____

_____

_____

2.4 Classify the following into raw materials and manufactured goods.

Fresh Fruit, Machinery, Gold, Clothing

Raw materials	**Manufactured goods**
2.4.1	2.4.3
2.4.2	2.4.4

(4 x 1) (4)

2.5 Read the CASE STUDY on *Exploitation in the work place* and answer the questions that follow.

Children are often exploited and abused in clothing sweatshop.

Amitosh Pravesh who is a 10-year-old boy from India. He works 16 hours a day hand-sewing clothing which is sold in supermarkets in Europe and America.
"I was bought from my parents' village. My father was paid a fee for me. I've been told I have to work off the fee the owner paid for me so I can go home, but I am working for free. The supervisor has told me because I am learning I don't get paid. It has been like this for four months.'
Last week, we spent four days working from dawn until about one o'clock in the morning of the following day. I was so tired I felt sick. If any of us cried, we were hit with a rubber pipe. Some of us had oily cloths stuffed in our mouths as punishment."

[Adapted from *Our World Our Society Social Sciences, Gr 6]*

2.5.1 Name the country where Amitosh Pravesh is from?

_____ (1)

2.5.2 How old is Amitosh Pravesh?

_____ (1)

2.5.3 Fill in the missing words:

Hand made clothing is sold in supermarkets in _____

and_____. (1 x 2) (2)

2.5.4 State whether the following statements are **TRUE** or **FALSE,**
e.g. 2.5.4 C True.

(a) Exploitation at work is when people are treated in an unfair way.

_____ (1)

(b) In an unfair trade people are paid higher wages.

_____ (1)

2.6 In a paragraph of about FIVE lines discuss how people like Amitosh Pravesh are being exploited in their work places? (5 x 1) (5)

_____

_____

_____

_____

_____

_____

_____

[25]

TOTAL SECTION B: 25
GRAND TOTAL: 40

Copyright reserved